# Using ratio language

**1**

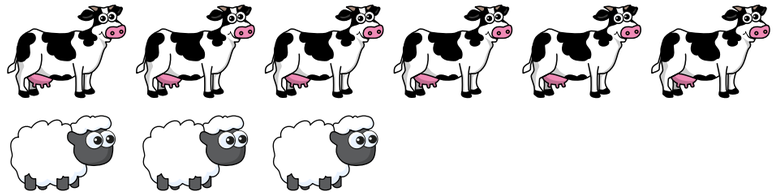

Complete the sentences.

For every 3 sheep there are ☐ cows.

For every 2 cows there is ☐ sheep.

**2** Circle groups to match the statements.

**a)**

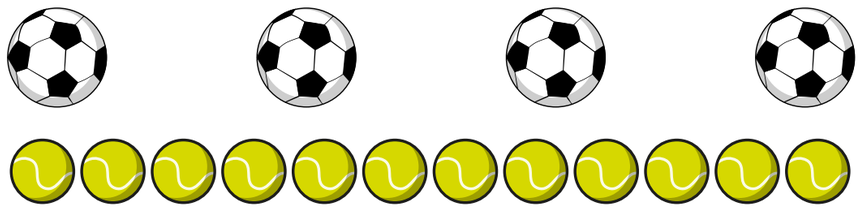

For every 1 football there are 3 tennis balls.

**b)**

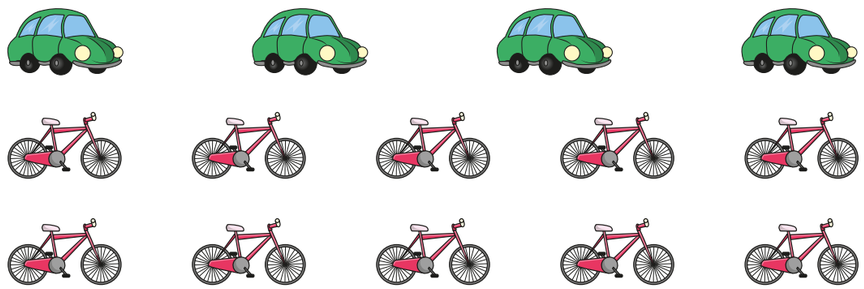

For every 2 cars there are 5 bicycles.

**3**

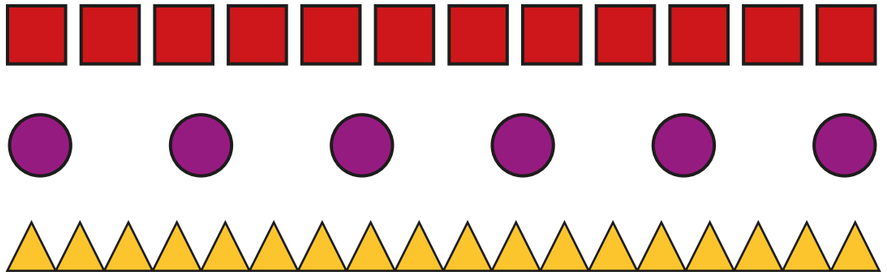

Here are some shapes.

Complete the sentences.

For every 6 squares there are ☐ circles.

For every 6 squares there are ☐ triangles.

For every 1 square there is ☐ a circle.

**4** **a)** Make a tower of cubes that has 3 green cubes for every 1 red cube.

**b)** Compare your tower to a partner's tower.

What is the same and what is different about your tower?

**5** For every 2 pencils there are 3 rulers.

Draw a picture to show this.

© White Rose Maths 2019

**6**

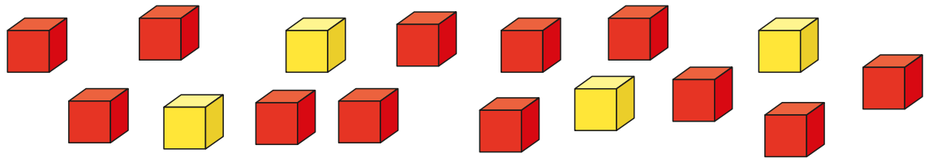

Write three different 'For every …' sentences for the cubes.

**7**

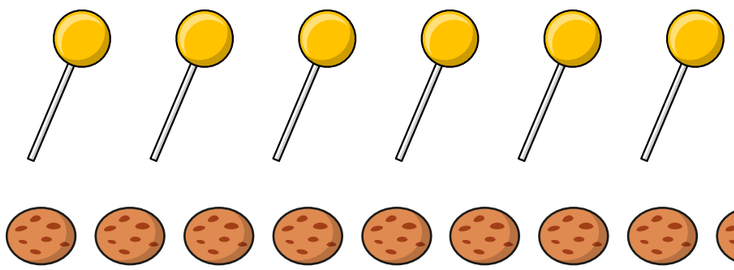

Teddy has 6 lollipops and 9 cookies.

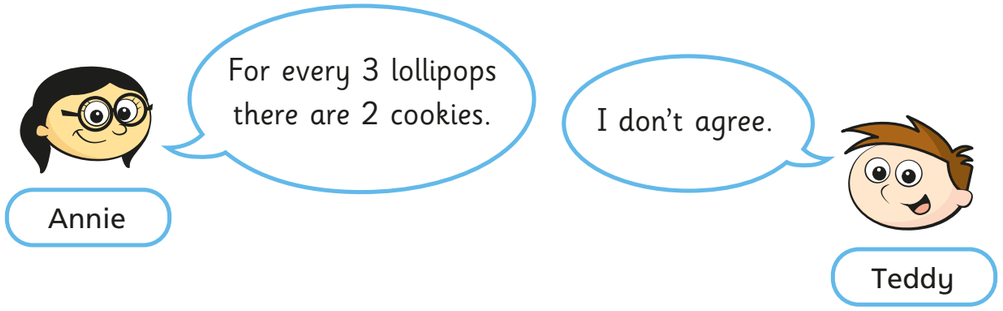


**a)** What mistake has Annie made?

**b)** Write a sentence to match the picture.

**8**

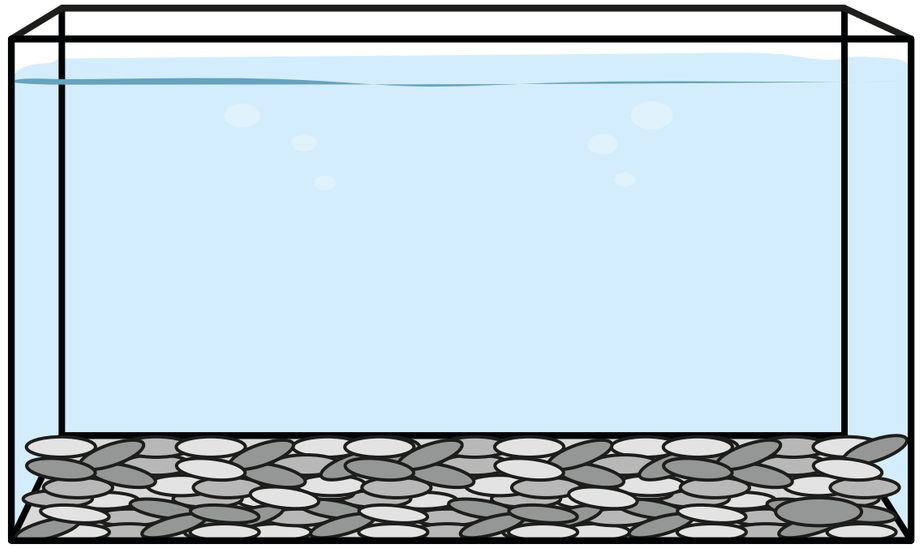

Filip has some fish.

For every 3 red fish he has 1 goldfish.

Tommy counts at least 20 fish in the tank.

Draw the fish in the tank.

**9** In Class 6, for every 2 girls there is 1 boy.

There are 12 girls in the class.

How many boys are in the class?
You can draw the children to help you.

© White Rose Maths 2019