3.3.21

Use a ruler to measure the length of these lines.

REMEMBER—You must line up the start of the line with 0 on your ruler (not the edge of the plastic).

Don't forget to use the centimetre side (CM)

A	_____	5cm
B	_____	
C	_____	
D	_____	
E	_____	
F	_____	
G	_____	
H	_____	

Which line was longest? _____

Which line was shortest? _____