22.1.21

At the end of our addition and subtraction unit, solve these mixed questions. Use your favourite method (e.g. to subtract – count back on a number line or cross out)

3 + 17 = ☐

10 – 4 = ☐

☐ = 6 + 6

☐ = 20 – 1

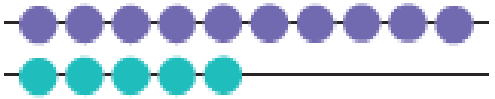

Compare the bead strings and calculate the difference.

☐

Match the calculations to the correct answers.

20 – 4 =	13
3 + 11 =	16
8 + 9 =	17
4 + 11 =	14
13 – 0 =	15

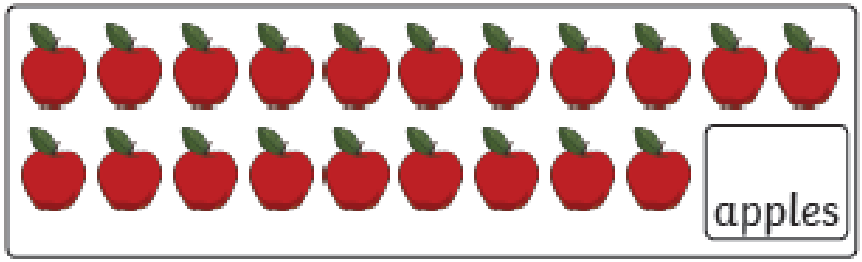

There are 20 apples on a tree. The farmer picks 8. How many apples are left on the tree?

apples